Να βρεις την απάντηση στις πιο κάτω πράξεις.
Το υλικό θα σε βοηθήσει.

25 + 10 = ☐

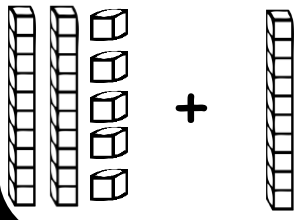

22 + 1 = ☐

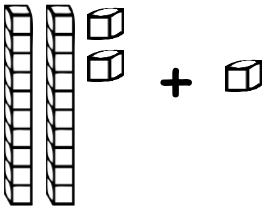

47 + 10 = ☐

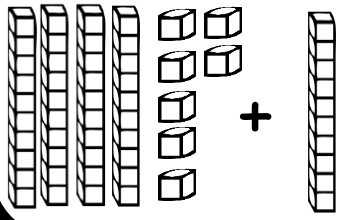

33 + 10 = ☐

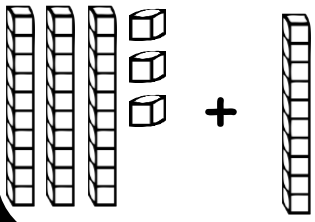

54 + 1 = ☐

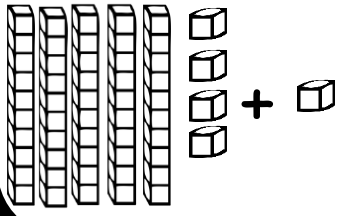

17 + 1 = ☐

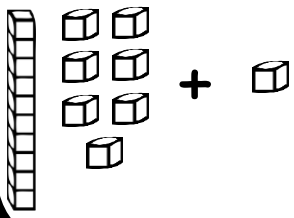

69 + 10 = ☐

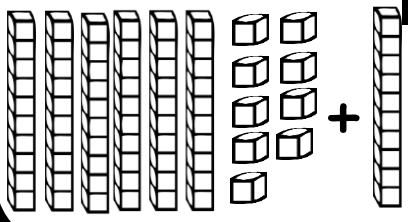

76 + 1 = ☐

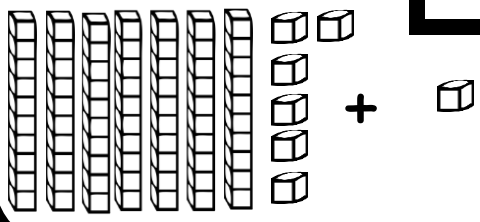

36 + 10 =

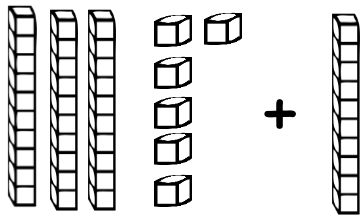

13 + 1 =

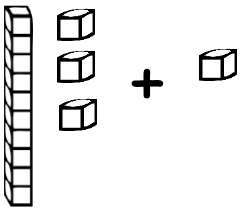

52 + 10 =

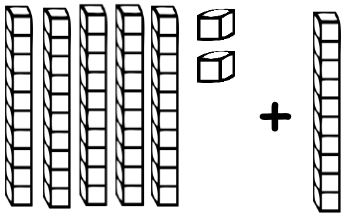

81 + 1 =

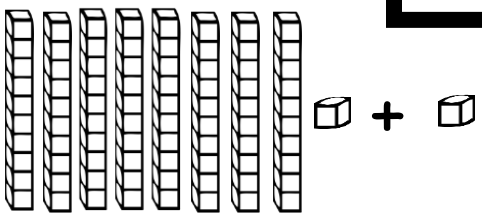

49 + 1 =

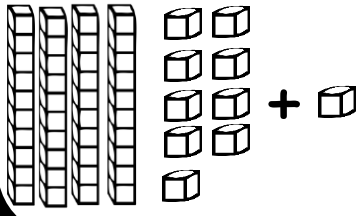

80 + 10 =

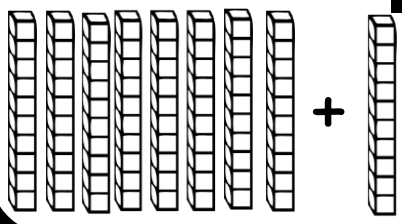

65 + 10 =

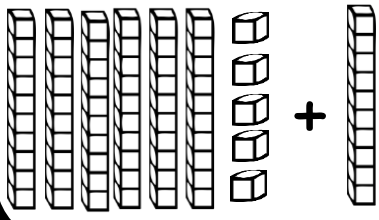

78 + 1 =

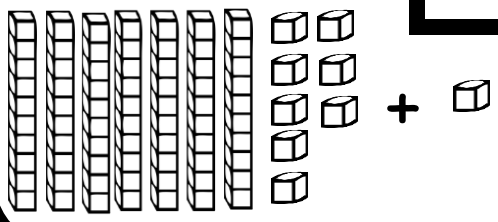

94 - 10 =

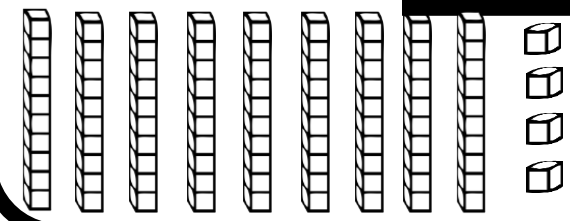

45 - 1 =

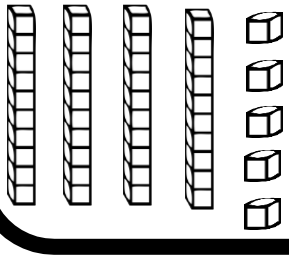

63 - 1 =

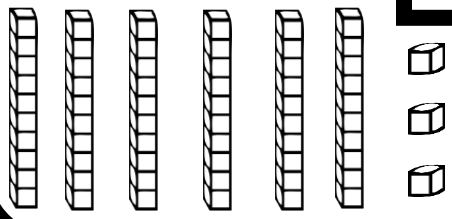

59 - 10 =

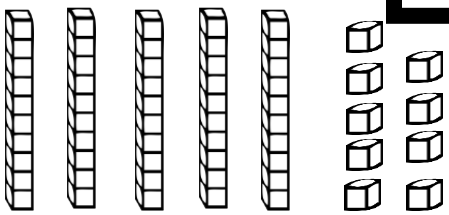

88 - 10 =

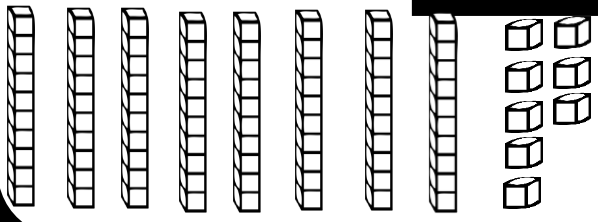

17 - 1 =

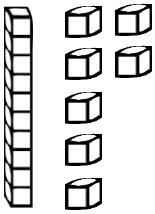

24 - 10 =

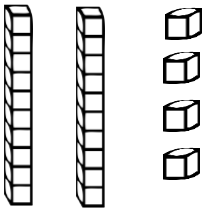

72 - 1 =

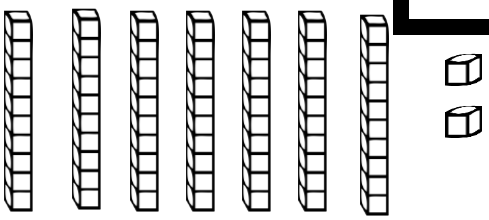

66 -

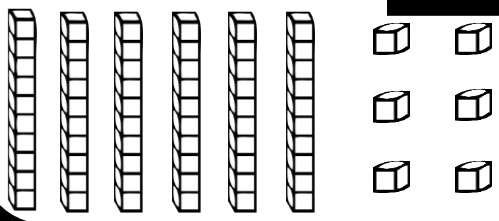

10 = ☐

51 - 1 = ☐

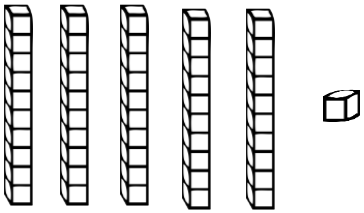

47 - 1 = ☐

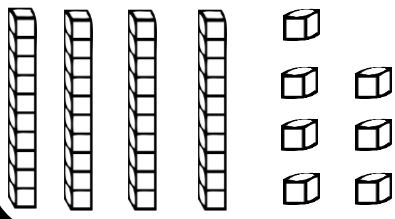

23 -

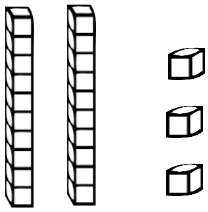

10 = ☐

94 -

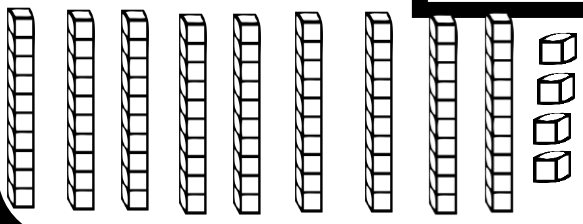

10 = ☐

36 - 1 = ☐

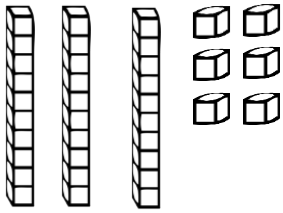

82 -

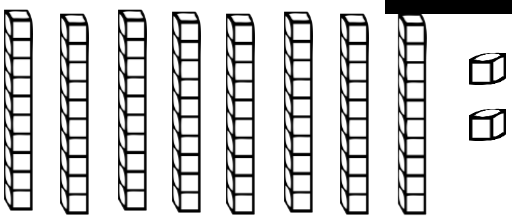

10 = ☐

16 -

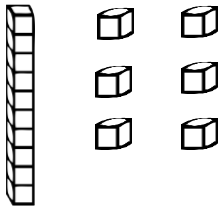

10 = ☐